Comparing two digit numbers: hungry alligators

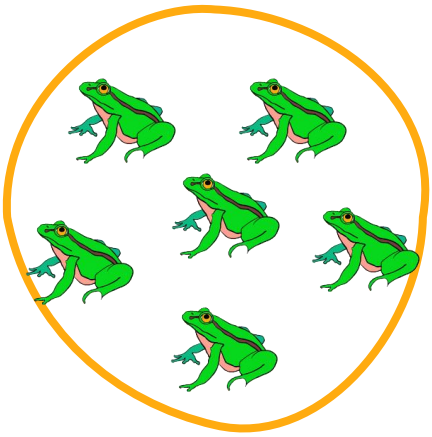

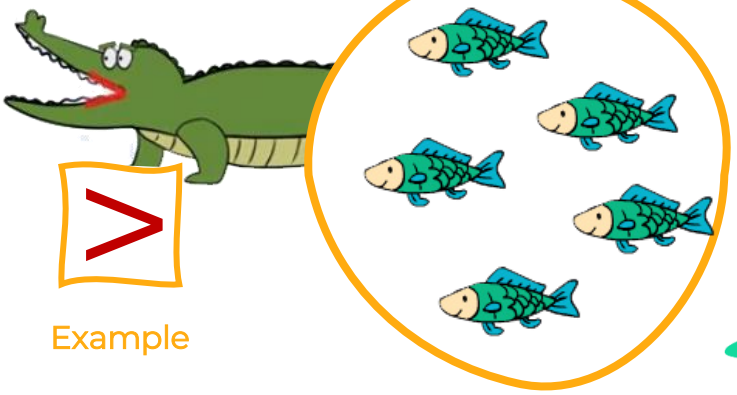

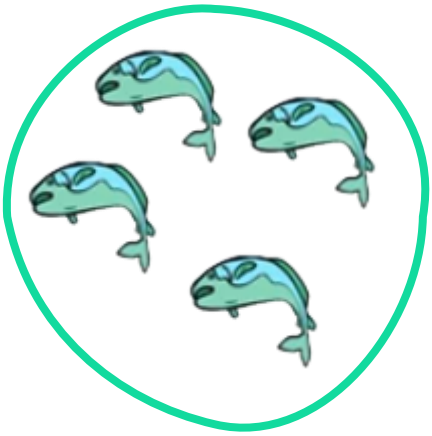

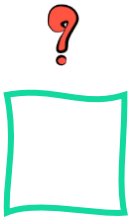

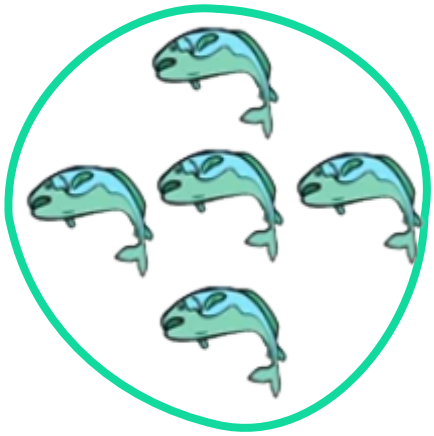

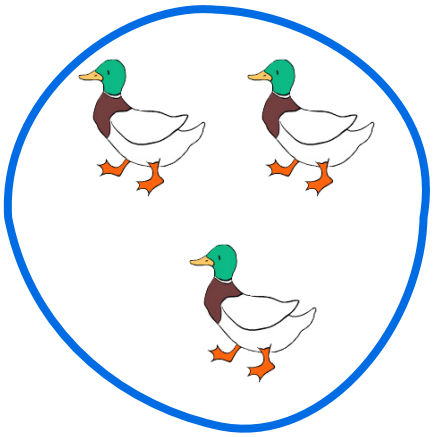

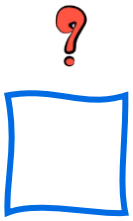

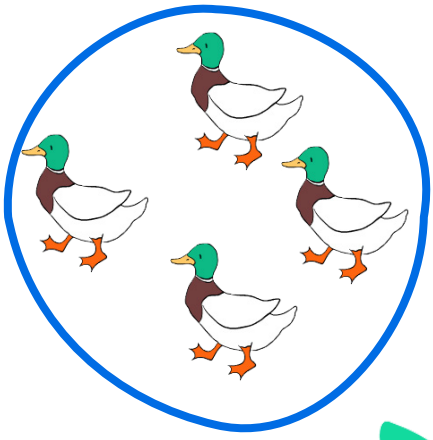

Count the fish and write the correct symbol

Visit us for much more at mightyowl.com

© MightyOwl, Inc. 2021

Comparing two digit numbers: hungry alligators

Count the pictures and circle which number sentence is correct.

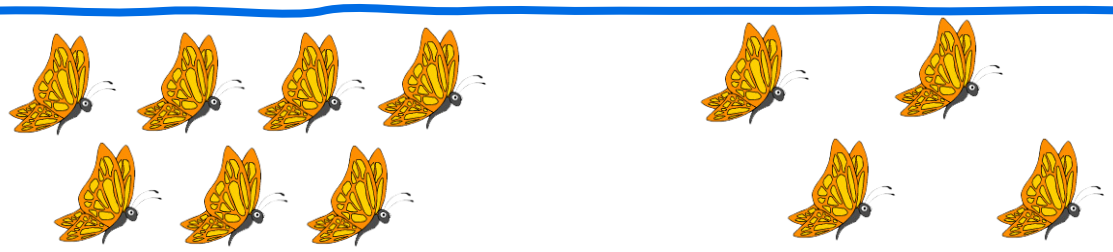

7 < 4 7 > 4

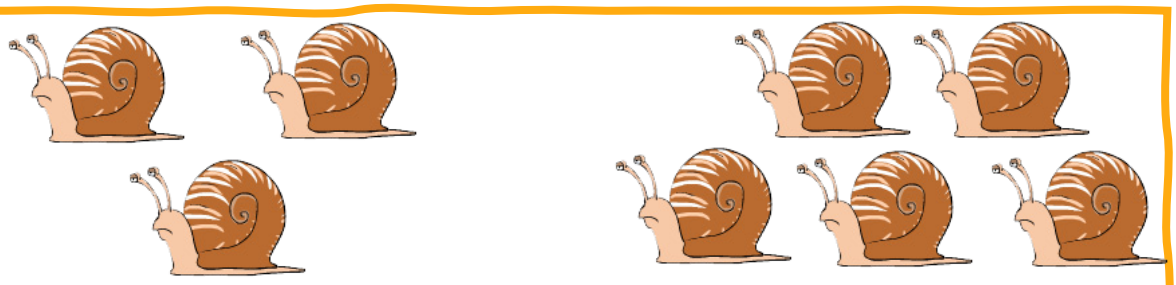

3 < 5 3 > 5

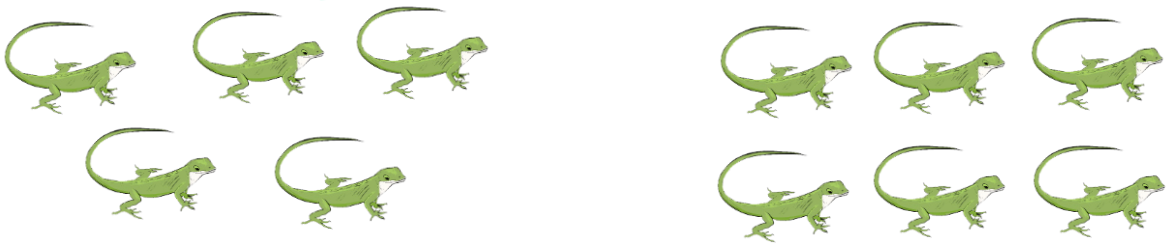

5 < 6 5 > 6

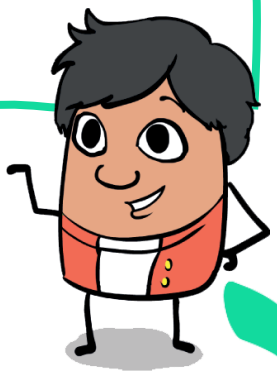

Visit us for much more at mightyowl.com

© MightyOwl, Inc. 2021