Name :

Date :

Mia's mighty magic shop - solving money word problems

Solve the problems below by drawing coins and counting money.

1.

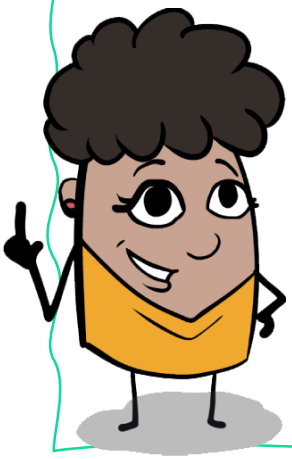

Latiffa has 1 quarter, 2 dimes, and 3 pennies. How much does she have?

2.

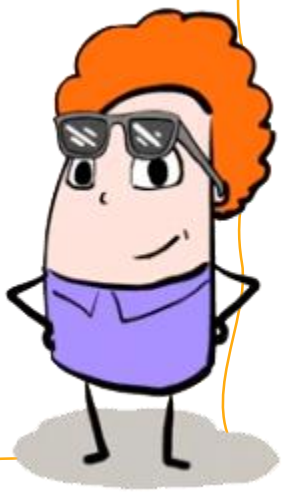

Eric has 2 dollar bills, 3 dimes, and 4 nickels. How much money does he have?

© MightyOwl, Inc. 2021

Mia's mighty magic shop - solving money word problems

Solve the problems below by counting money and comparing amounts.

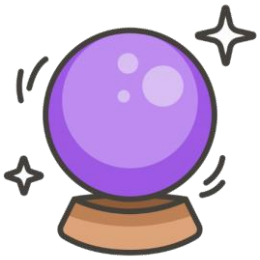

89¢

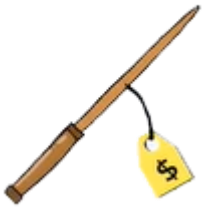

15¢

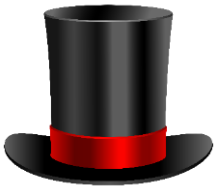

1.40¢

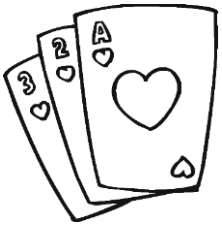

70¢

1.

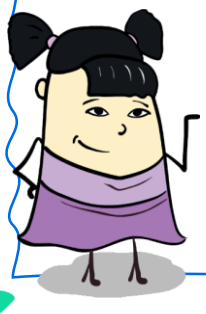

Sue wants to buy a magic 8 ball that costs 89¢. She has 7 dimes and 4 pennies. Does she have enough money? How do you know?

2.

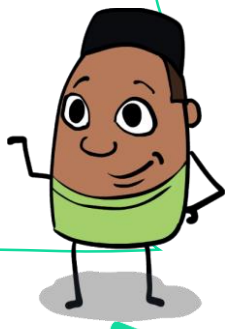

Will's dad gave him 4 quarters, 3 nickels, and 9 pennies for a new magic toy.. Which toy can be buy?

© MightyOwl, Inc. 2021

3.

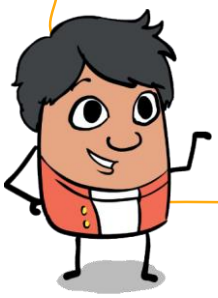

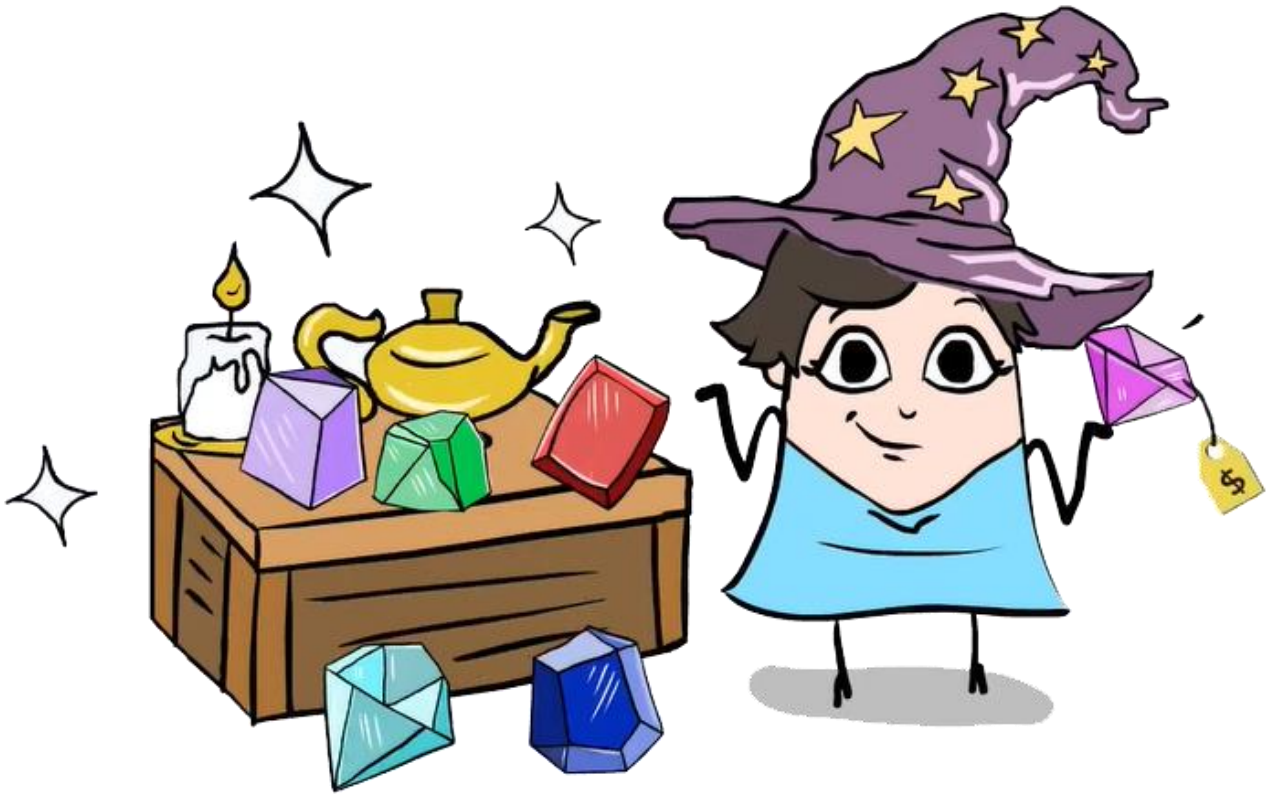

Lucas brought 5 dimes, 1 quarter, and 6 pennies to the store. Can he buy a deck of cards?

© MightyOwl, Inc. 2021