How many do you have? - counting to 20

Count the number of objects in each group. Write the total number on the line. Remember, mark which item you have already counted!

Example

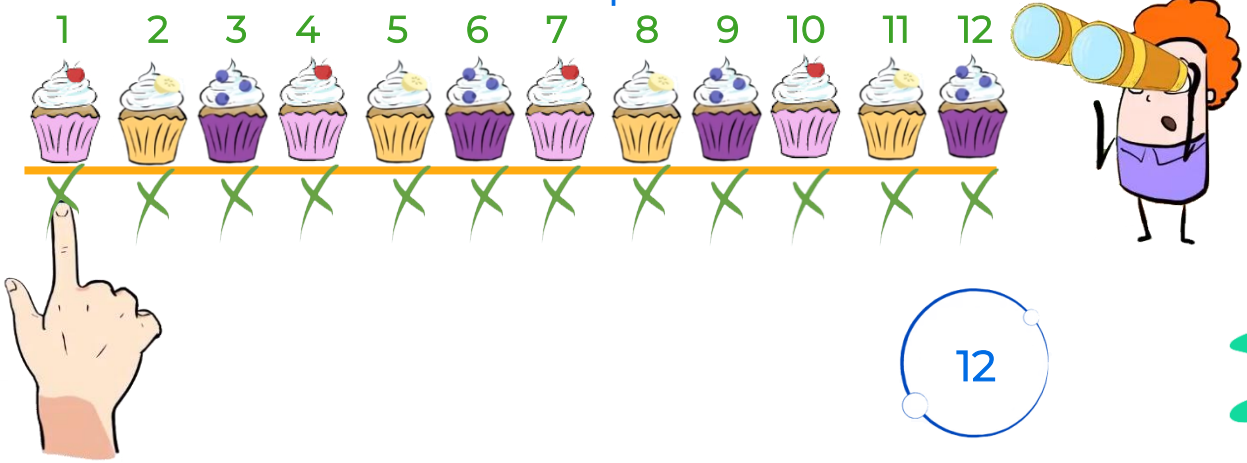

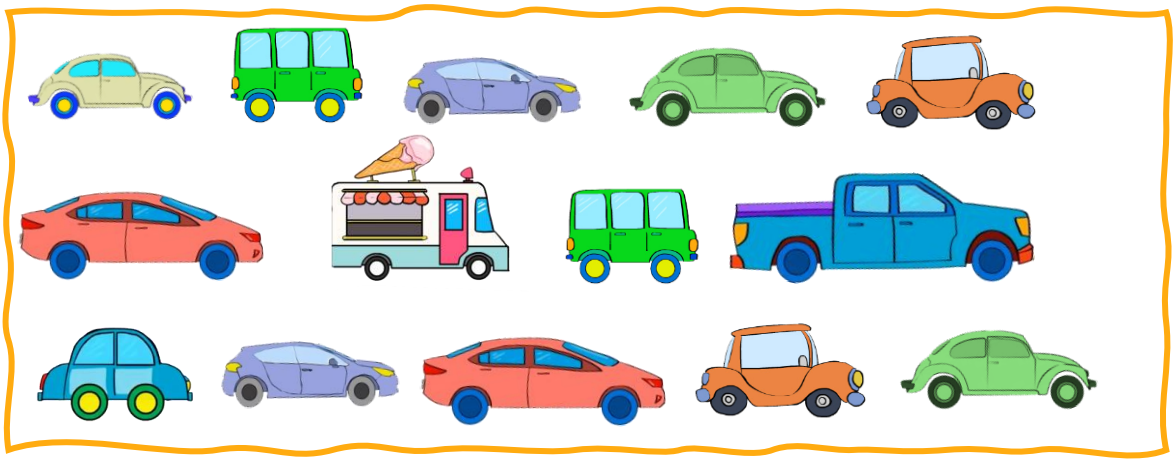

© MightyOwl, Inc. 2021

How many do you have? - counting to 20

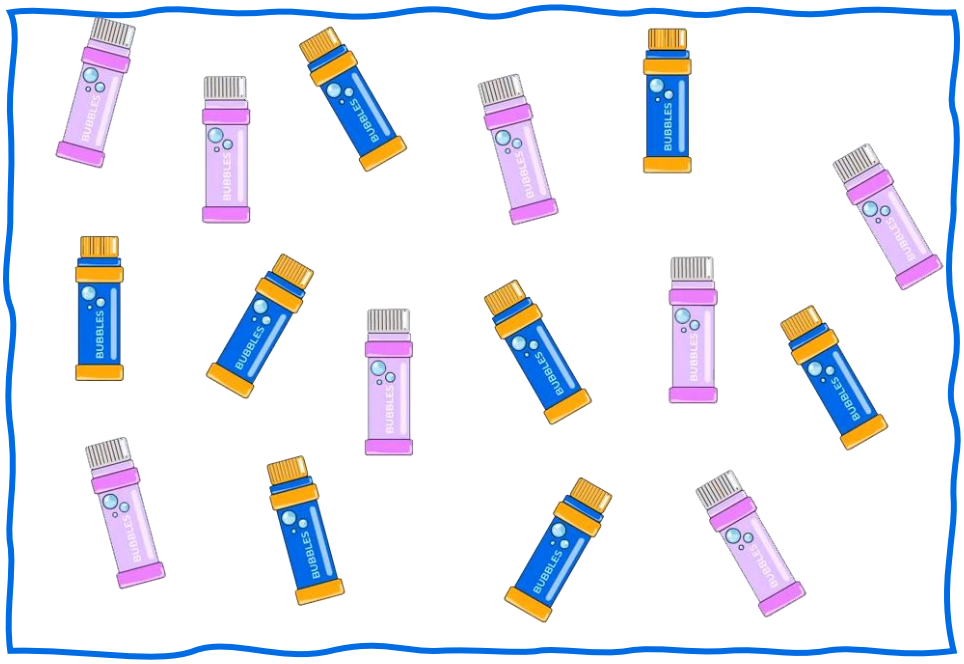

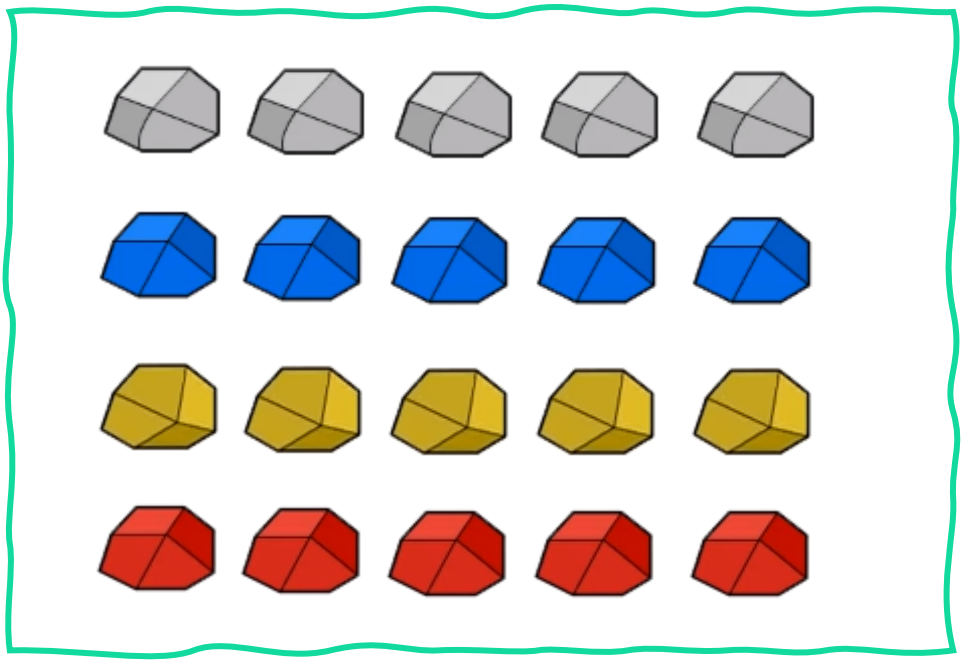

Visit us for much more at mightyowl.com

© MightyOwl, Inc. 2021

How many do you have? - counting to 20

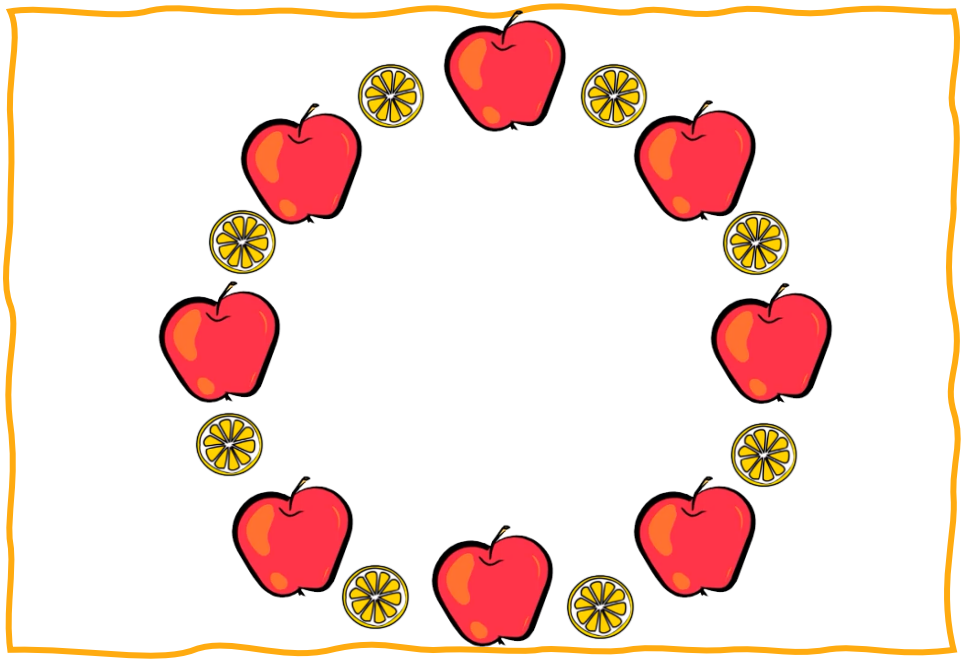

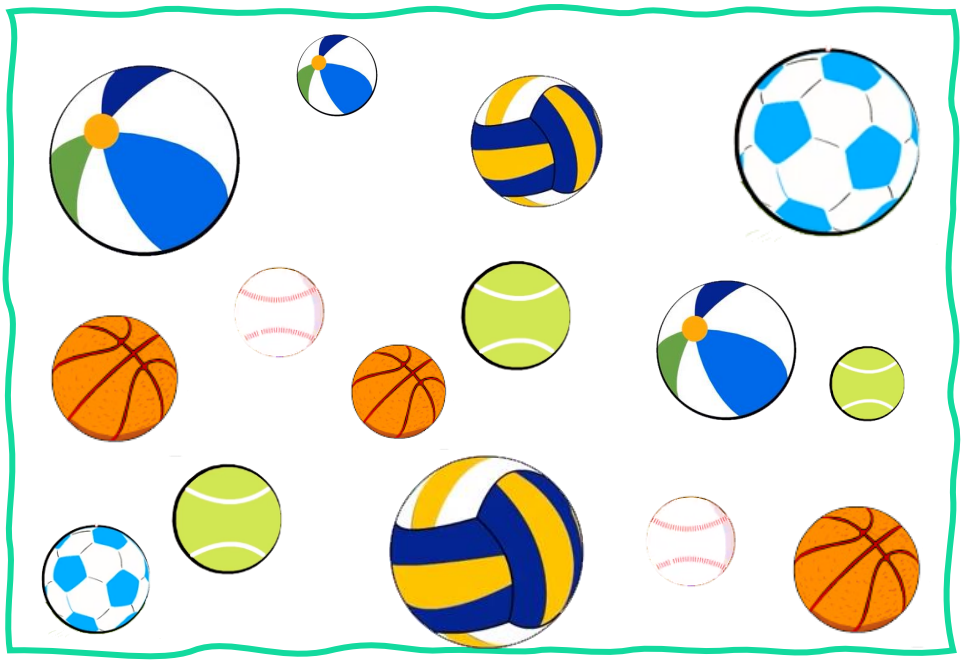

Visit us for much more at mightyowl.com

© MightyOwl, Inc. 2021

How many do you have? - counting to 20

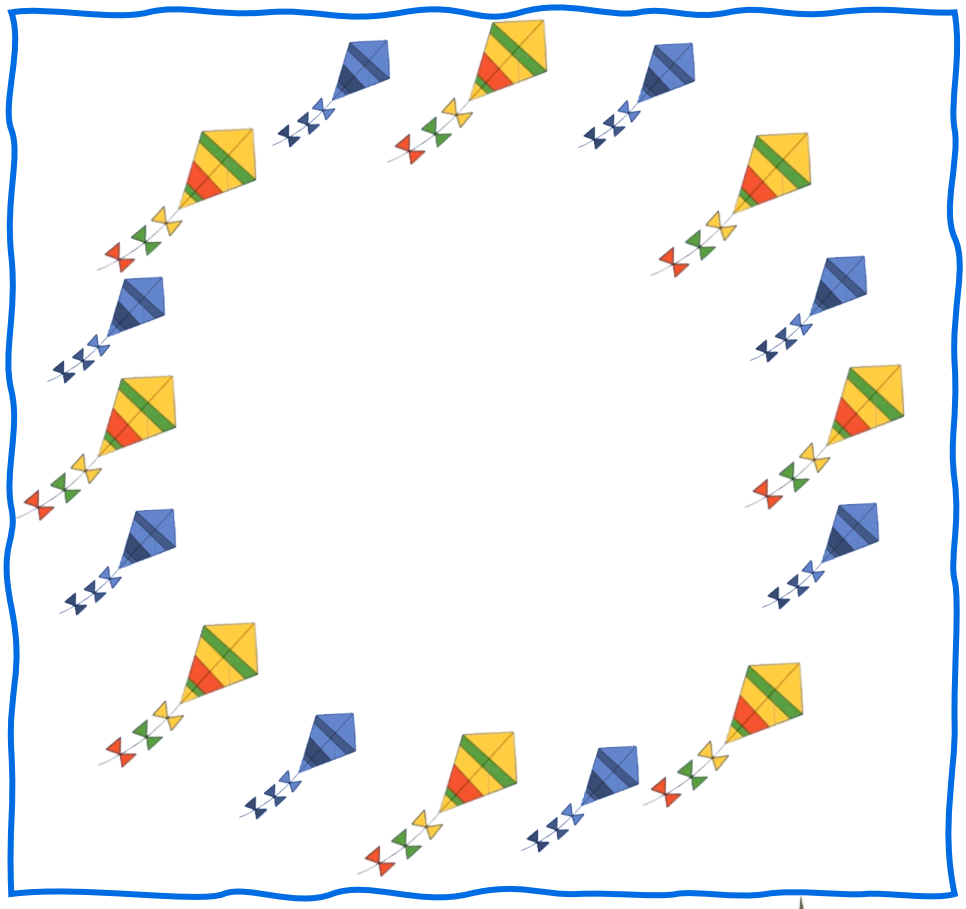

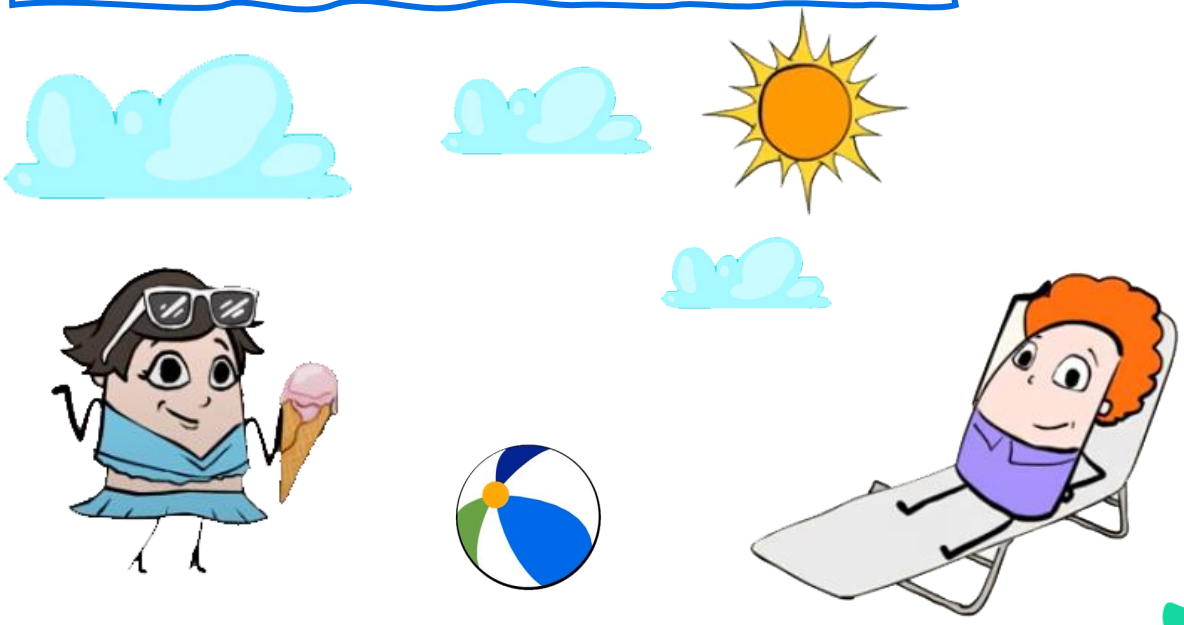

Visit us for much more at mightyowl.com

© MightyOwl, Inc. 2021