Zero the Hero saves the day - understand place value

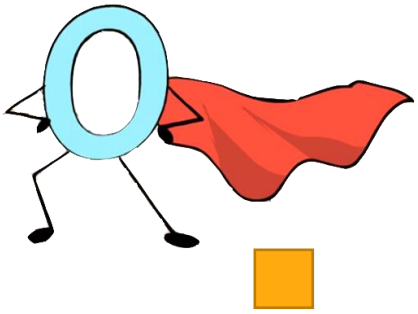

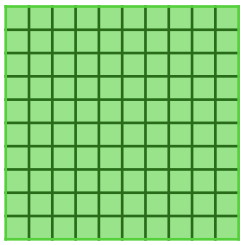

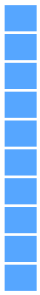

Match each Base Ten Block to its value.

ones

tens

hundreds

Draw Base Ten Blocks to represent each number and fill in the table. Follow the example.

604

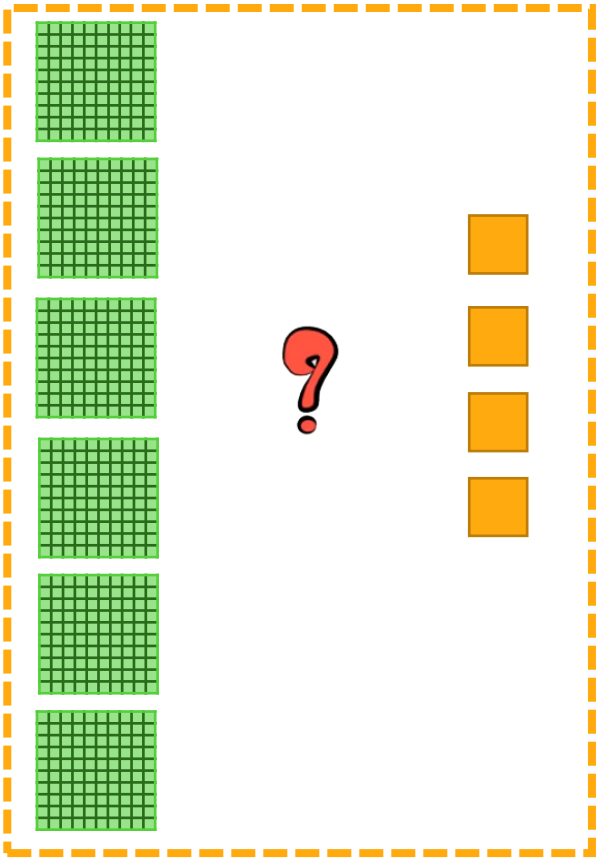

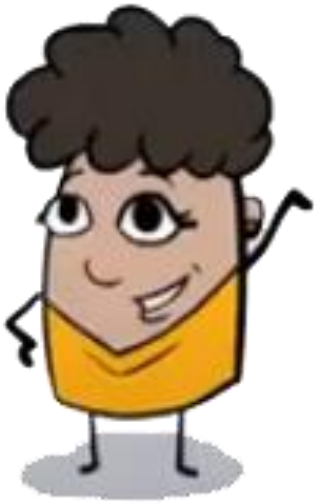

Example

Hundreds	Tens	Ones
6	0	4

Visit us for much more at mightyowl.com

© MightyOwl, Inc. 2021

Zero the Hero saves the day - understand place value

512

Hundreds	Tens	Ones

409

Hundreds	Tens	Ones

Visit us for much more at mightyowl.com

© MightyOwl, Inc. 2021

Zero the Hero saves the day - understand place value

326

Hundreds	Tens	Ones

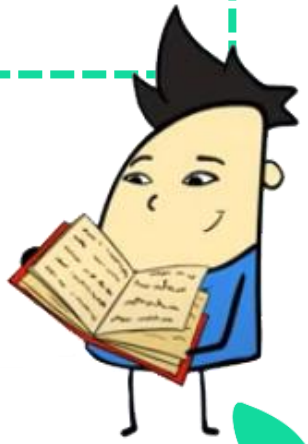

289

Hundreds	Tens	Ones

Visit us for much more at mightyowl.com

© MightyOwl, Inc. 2021

Zero the Hero saves the day - understand place value

For each picture of base ten blocks, write the number in the table provided.

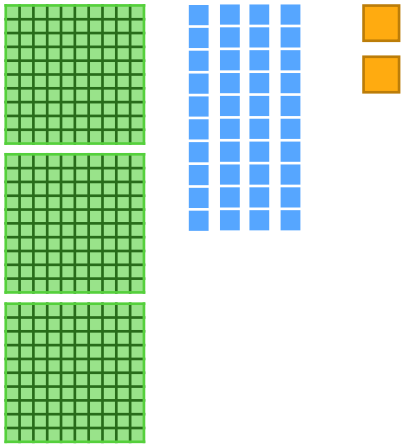

Hundreds	Tens	Ones

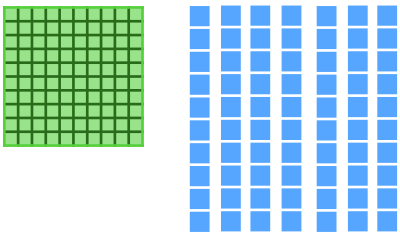

Hundreds	Tens	Ones

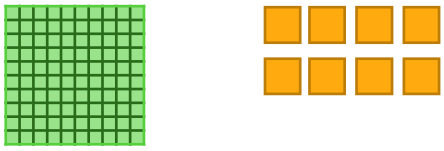

Hundreds	Tens	Ones

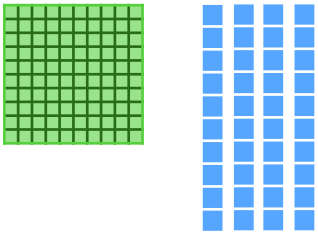

Hundreds	Tens	Ones

Visit us for much more at mightyowl.com

© MightyOwl, Inc. 2021