Inspired Instruction

Write the number of sides of each shape. Next, draw a line to each shape's name.

Shape	Number of Sides
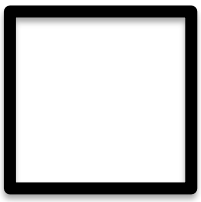	
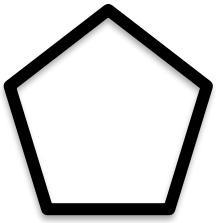	
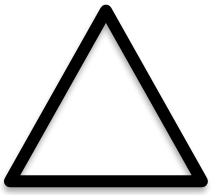	
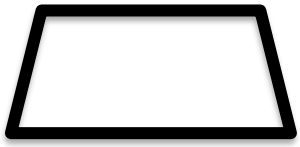	
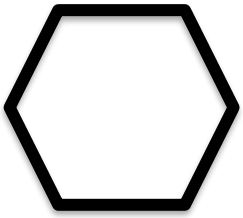	

Hexagon

Triangle

Trapezoid

Pentagon

Square

© 2021 Inspired Instruction, LLC. All Rights Reserved.

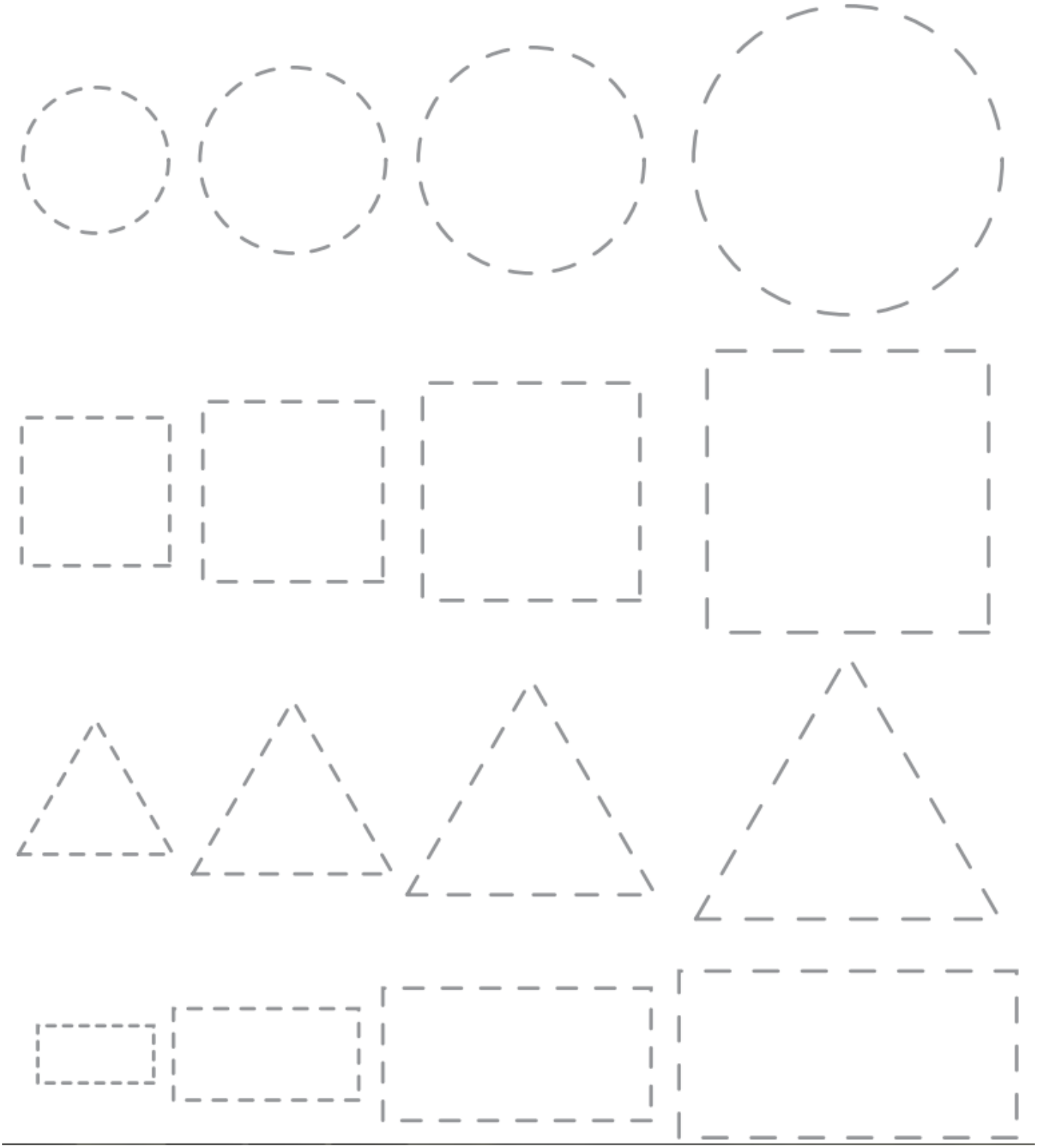

Practice tracing, coloring, and cutting shapes

© 2021 Inspired Instruction, LLC. All Rights Reserved.