Numberblocks: Easter Egg Hunt Combining Two Groups

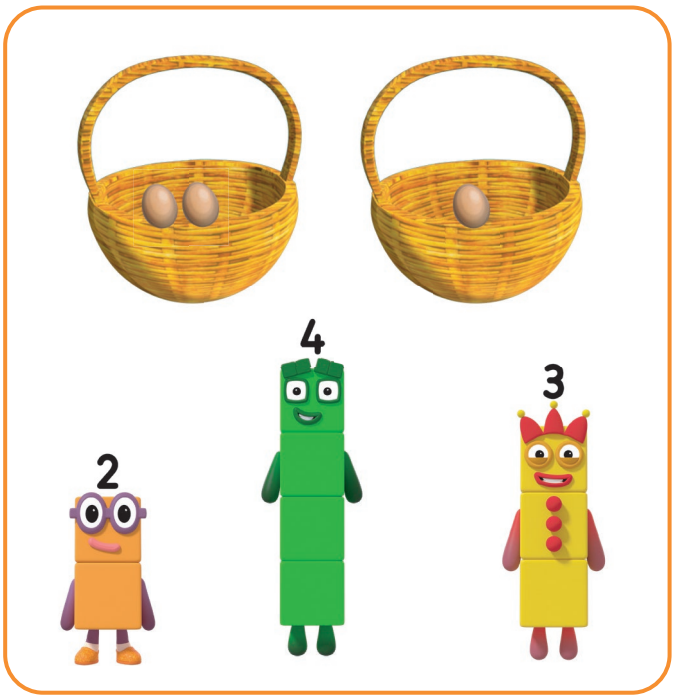

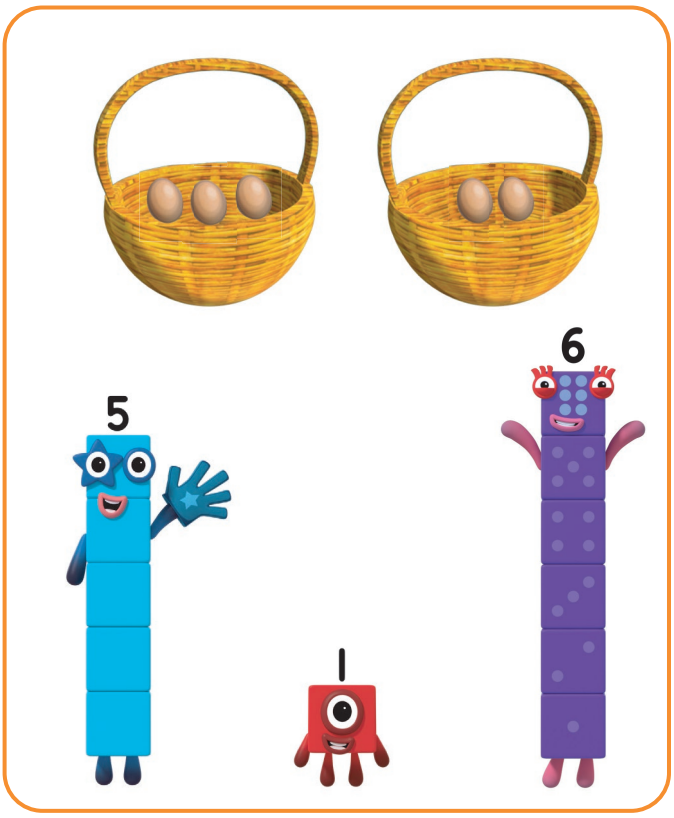

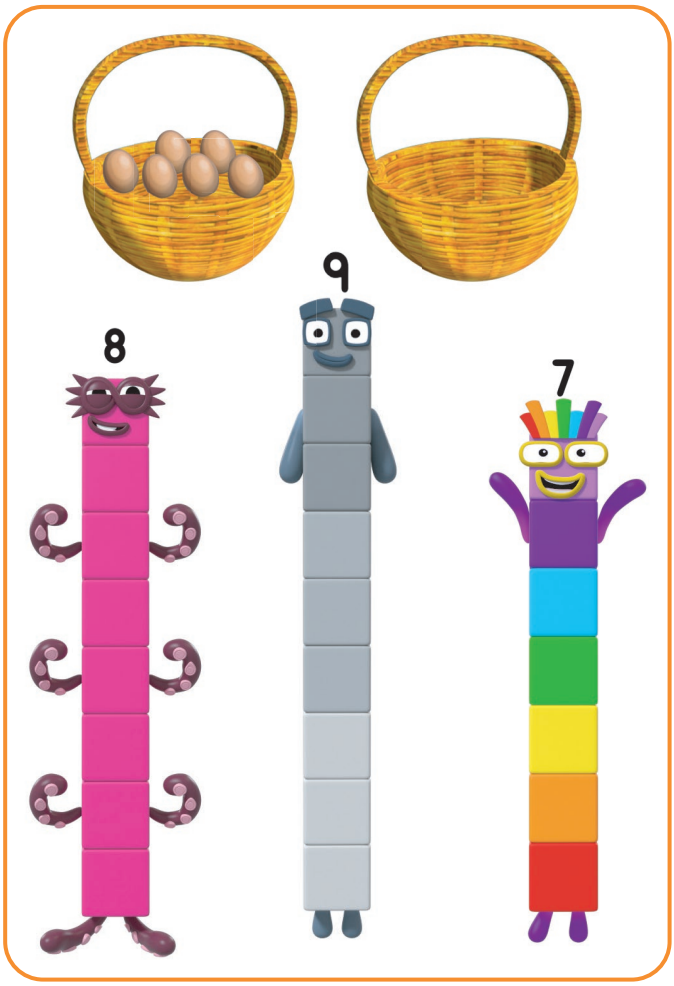

The Numberblocks have been on an Easter egg hunt! Can you work out which Numberblock the baskets belong to? Circle the Numberblock to show your answer.

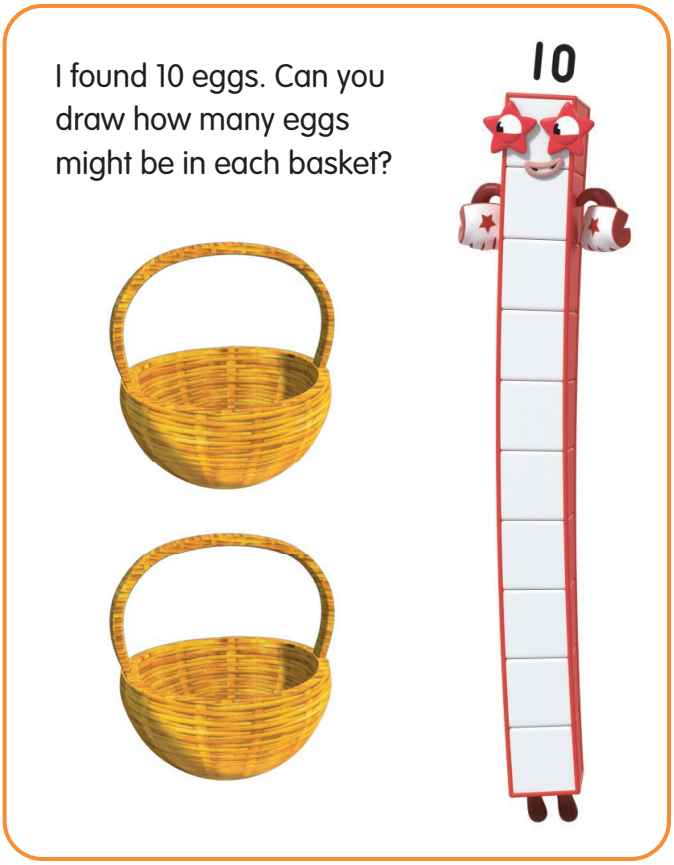

I found 10 eggs. Can you draw how many eggs might be in each basket?

Numberblocks

As seen on CBeebies BBC

@Numberblocks
@Numberblocks
@Numberblocks
Numberblocks

Make sure you download Numberblocks World for fun activities and games!

Continue the adventure at numberblocks.tv

Game

LEVEL 2

©Alphablocks Ltd 2022